Chapter-1
Rational Numbers
Module 4

By R C Tandi,
AECS TURAMDIH

1.4 Rational Numbers between Two Rational Numbers

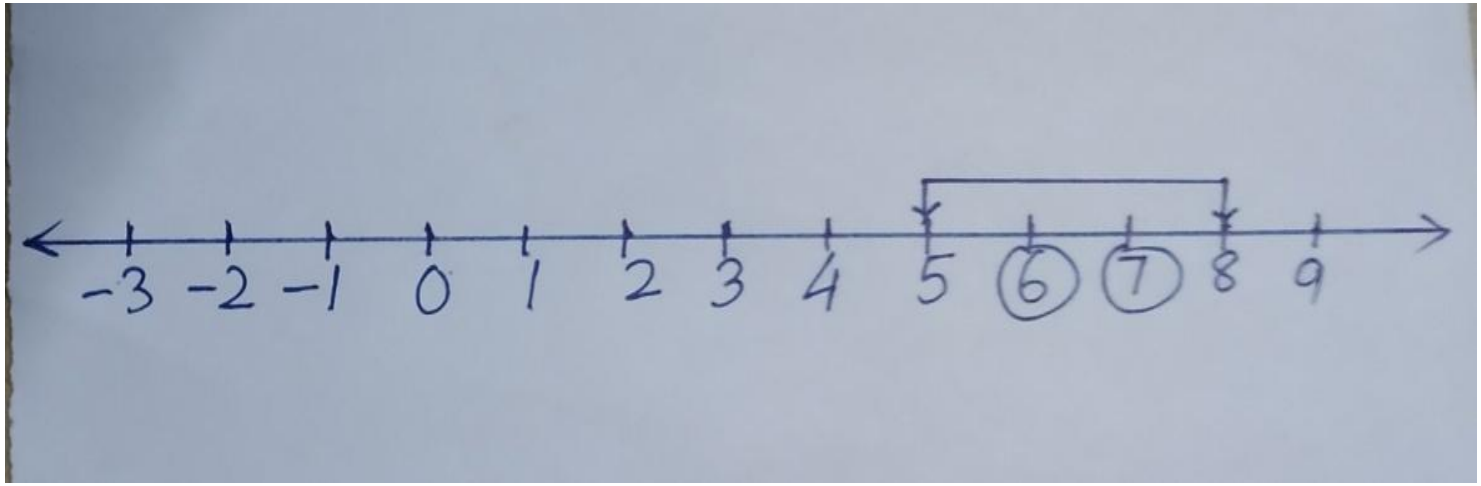

Can you say how many natural numbers are there between 5 and 8

- Two. They are 6 and 7.

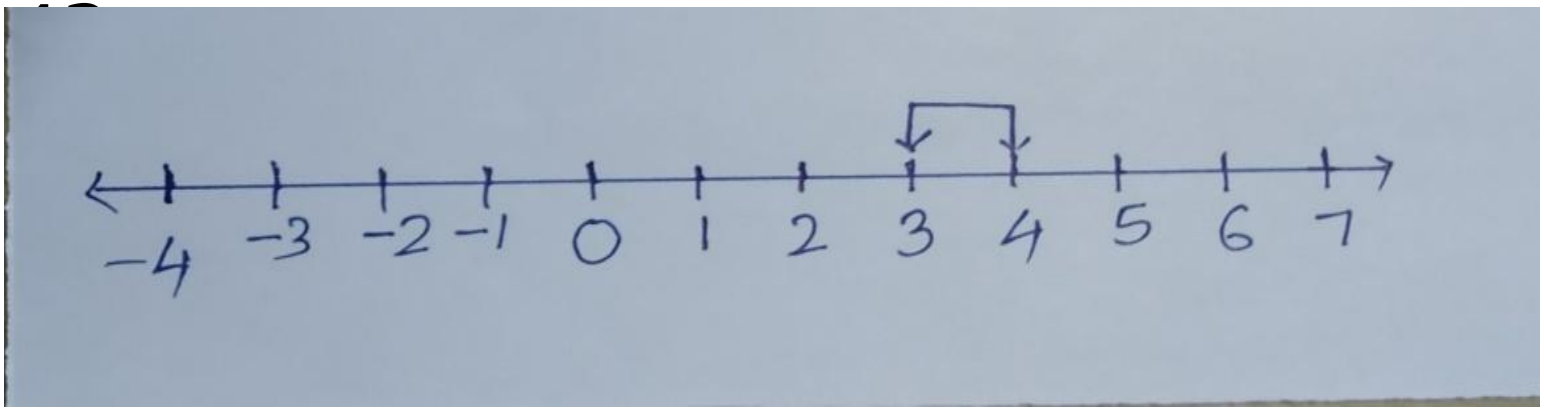

Can you say how many natural numbers are there between 3 and

- No number.

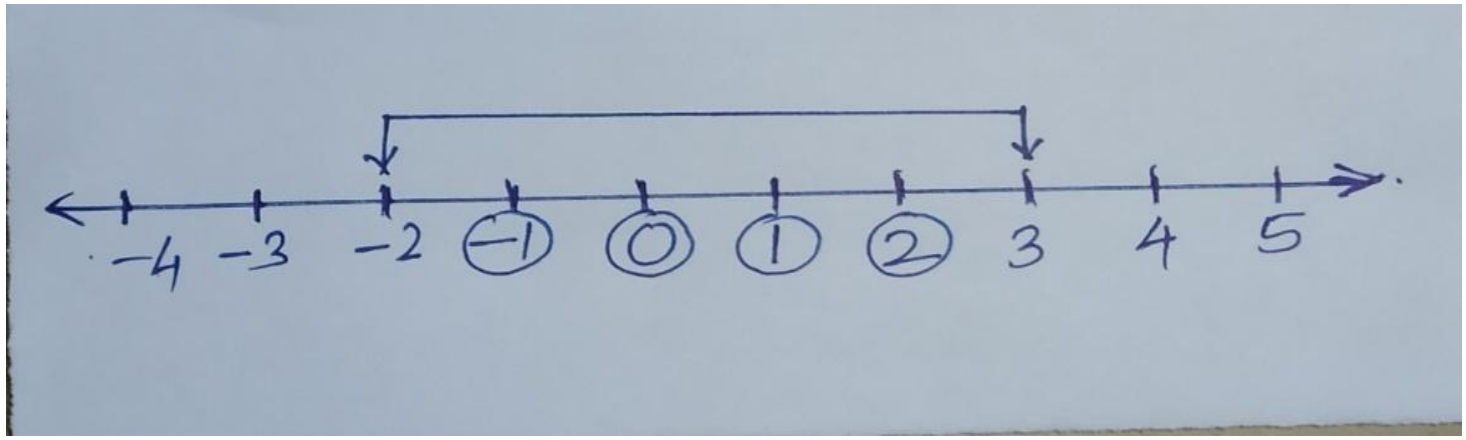

Now how many integers are there between -2 and 3 ?

- Four. They are

From this discussion we can say that:

- *There is finite number of natural numbers between any two natural numbers.*

- *There are finite numbers of integers between any two integers.*

Q. How many rational numbers are there between $\frac{2}{7}$ and $\frac{6}{7}$?

$$\frac{2}{7} = \frac{2 \times 10}{7 \times 10} = \frac{20}{70} \quad and \quad \frac{6}{7} = \frac{6 \times 10}{7 \times 10} = \frac{60}{70}$$

The numbers : $\frac{21}{70}, \frac{22}{70}, \frac{23}{70} \ldots till \ \frac{59}{70}$

fall between $\frac{2}{7}$ and $\frac{6}{7}$

Now as done above $\frac{2}{7}$ *and* $\frac{6}{7}$

can be written as:

$$\frac{2}{7} = \frac{2\times100}{7\times100} = \frac{200}{700} \quad and \quad \frac{6}{7} = \frac{6\times100}{7\times100} = \frac{600}{700}$$

- *There are infinite numbers of rational number between any two rational numbers.*

Q. Find any two rational numbers between 3 and 5.

Solution: $3 = \frac{30}{10}$ *and* $5 = \frac{50}{10}$

Thus, we have $\frac{31}{10}, \frac{32}{10}, \frac{33}{10}, \ldots \frac{49}{10}$

betwen $\frac{30}{10}$ *and* $\frac{50}{10}$

or we can say between 3 and 5.

Two rational numbers between 3 and 5 are: $\frac{31}{10}$ *and* $\frac{32}{10}$

Another method:

Q. Find a rational number between $\frac{1}{8}$ *and* $\frac{3}{4}$

Solution:

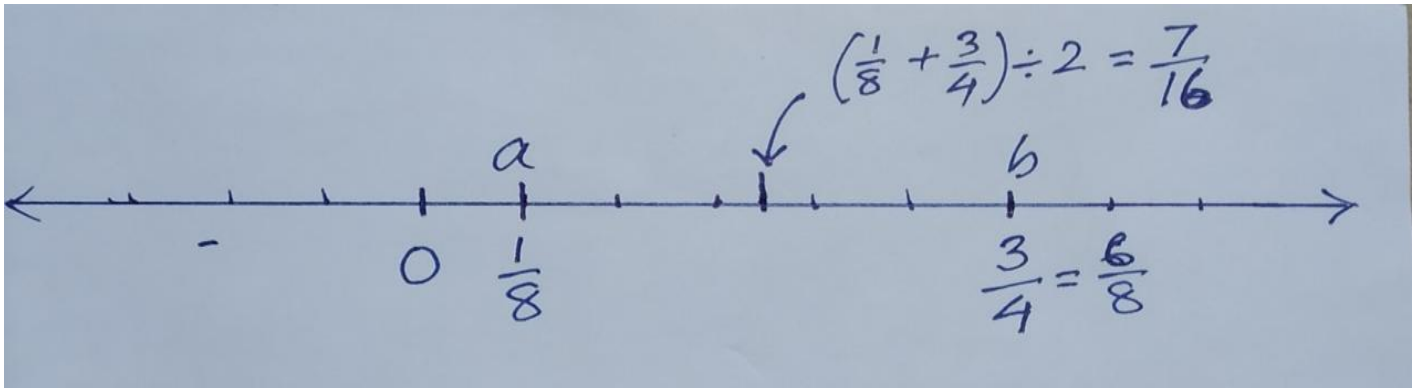

To find a rational number between two rational numbers by alternative method we will find the mean of two given numbers.

The sum is:

$$\frac{1}{8} + \frac{3}{4} = \frac{1+6}{8} = \frac{7}{8}$$

Now divide the sum by 2

$$\frac{7}{8} \div 2 = \frac{7}{8} \times \frac{1}{2} = \frac{7}{16}$$

Symbolically, we can write for any two rational numbers a and b such that: $a < b$

Then $\frac{a+b}{2}$ lies between a and b.

That is, $$a < \left(\frac{a+b}{2}\right) < b$$

Q. Find any two rational numbers between $\frac{3}{4}$ and $\frac{5}{3}$

Solution:

$$\frac{3}{4} = \frac{3 \times 3}{4 \times 3} = \frac{9}{12} \; and \; \frac{5}{3} = \frac{5 \times 4}{3 \times 4} = \frac{20}{12}$$

Now, the rational between them will be : $\frac{10}{12}, \frac{11}{12}, \frac{12}{12}, \ldots till \; \frac{19}{12}$.

So, any two rational numbers between $\frac{9}{12}$ and $\frac{20}{12}$ are:

$$\frac{11}{12} \; and \; \frac{19}{12}$$

RECAPETULATION OF THE LESSION

- Rational numbers are closed under addition, subtraction and multiplication.
- The operation addition and multiplication are commutative and associative for rational numbers.
- Zero is called the additive identity for rational numbers.
- One is called the multiplicative identity for rational numbers.
- The additive inverse of a rational number $\frac{p}{q}$ is $-\frac{p}{q}$
- For all rational numbers a,b and c:

$$a(b+c) = ab + ac$$

$$a(b-c) = ab - ac$$

This is called the distributivity of rational number.

- There are infinite number of rational numbers between any two rational numbers.

THANK YOU